2.4 Enzymes

Question Paper

Course	DP IB Biology
Section	2. Molecular Biology
Topic	2.4 Enzymes
Difficulty	Medium

Time allowed: 60

Score: /42

Percentage: /100

© 2015–2023 Save My Exams, Ltd. · Revision Notes, Topic Questions, Past Papers

Question 1a

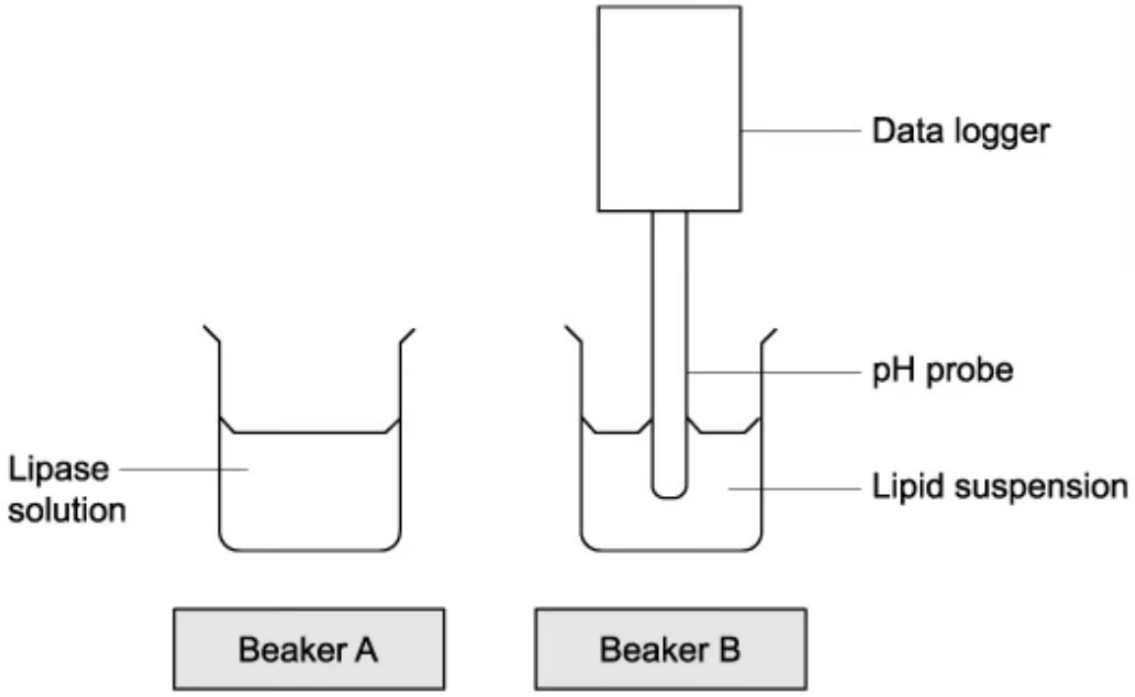

a) Lipase is an enzyme that breaks down lipids. The diagram below shows an experiment set up by a teacher to investigate the effect of lipase concentration on the hydrolysis of lipids.

The pH of beaker B is measured for 3 minutes at the start of the experiment. Beaker A containing lipase solution is added to beaker B. The data logger recorded the change in pH over the next 5 minutes.

State, with a reason, the predicted change in pH after the lipase has been added.

[3 marks]

© 2015–2023 Save My Exams, Ltd. · Revision Notes, Topic Questions, Past Papers

Question 1b

b) State **two** variables that must be controlled to carry out the experiment in part (a) accurately and reliably.

[2 marks]

Question 1c

c) For the experiment in part (a), draw a results table that could be used to record the results of the investigation. Your table should include suggested enzyme concentrations, and units should be stated.

[3 marks]

© 2015–2023 Save My Exams, Ltd. · Revision Notes, Topic Questions, Past Papers

Question 2a

a) A protease is an enzyme that digests protein. A research scientist isolated protease **C** from a particular species of bacteria. The researcher investigated the effect of temperature on the rate of hydrolysis of a protein by protease **C**. The unprocessed results can be seen in the table below.

Temperature / °C	Mass of protein hydrolysed after 4 minutes / mg	Rate of hydrolysis /
10	470	
15	990	
20	1 180	
25	1 310	
35	1 030	
45	420	
60	110	

Calculate (with appropriate units) the missing details in the table above.

[2 marks]

© 2015–2023 Save My Exams, Ltd. · Revision Notes, Topic Questions, Past Papers

Question 2b

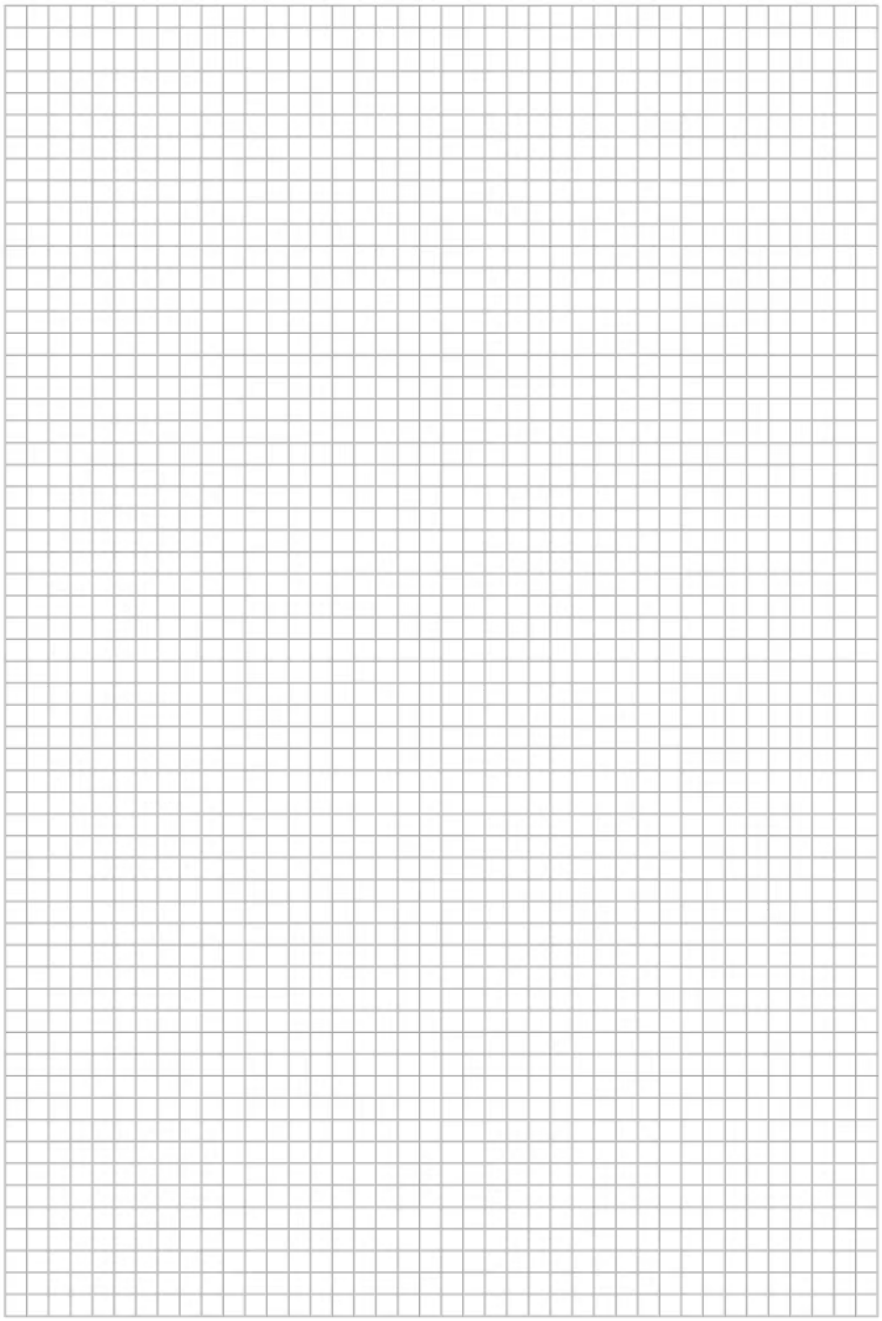

b) Draw a graph of the results seen in part (a). Your graph should include an accurate scale and correct axis labels.

[4 marks]

© 2015–2023 Save My Exams, Ltd. · Revision Notes, Topic Questions, Past Papers

Question 2c

c) Suggest how the research scientist controlled the pH throughout the experiment.

[1 mark]

Question 3a

a) Explain the aspect of enzyme and substrate structure that enables successful catalysis of a biochemical reaction.

[2 marks]

© 2015–2023 Save My Exams, Ltd. · Revision Notes, Topic Questions, Past Papers

Question 3b

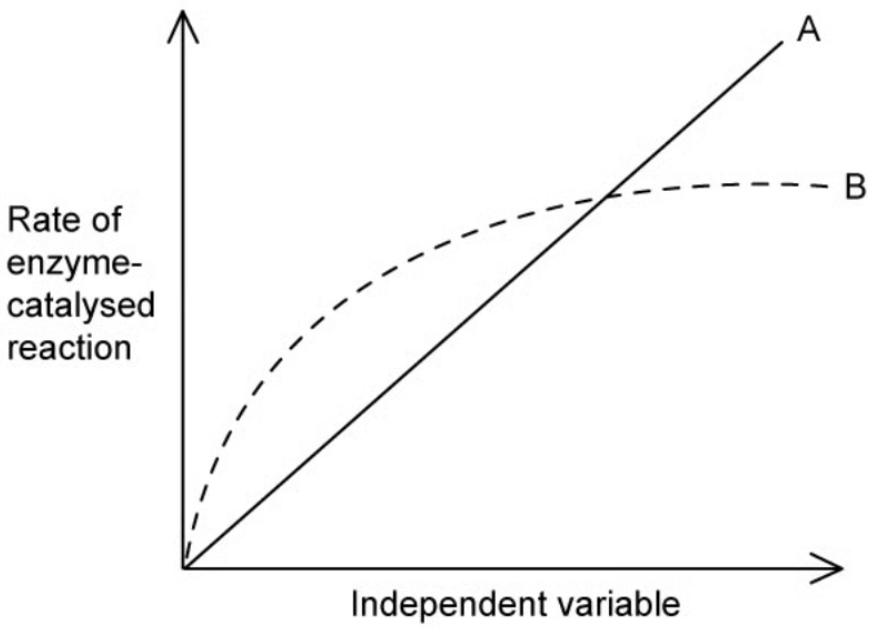

b) The sketch graph below shows how the rate of an enzyme-catalysed reaction varies for two separate independent variables. For curve **A** the independent variable is the concentration of enzyme.

Identify the independent variable for Curve **B**.

[1 mark]

© 2015–2023 Save My Exams, Ltd. · Revision Notes, Topic Questions, Past Papers

Question 3c

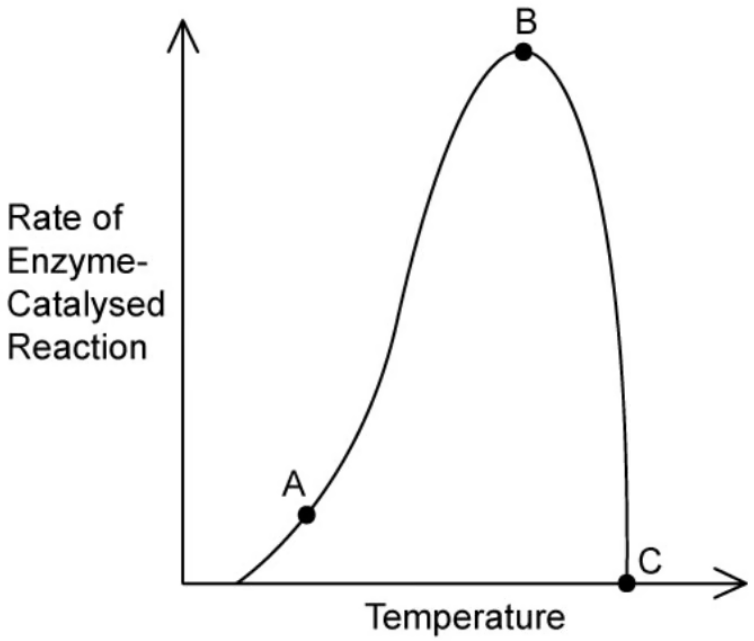

c) The sketch graph below shows how the rate of an enzyme-catalysed reaction varies as temperature changes.

Explain the rates of reaction at positions **A**, **B**, and **C** on the curve.

[3 marks]

Question 4a

a) Enzymes can be used in various industrial processes.

Suggest **one** reason why the use of enzymes in industry offers a commercial benefit over non-enzymatic processes.

[1 mark]

© 2015–2023 Save My Exams, Ltd. · Revision Notes, Topic Questions, Past Papers

Question 4b

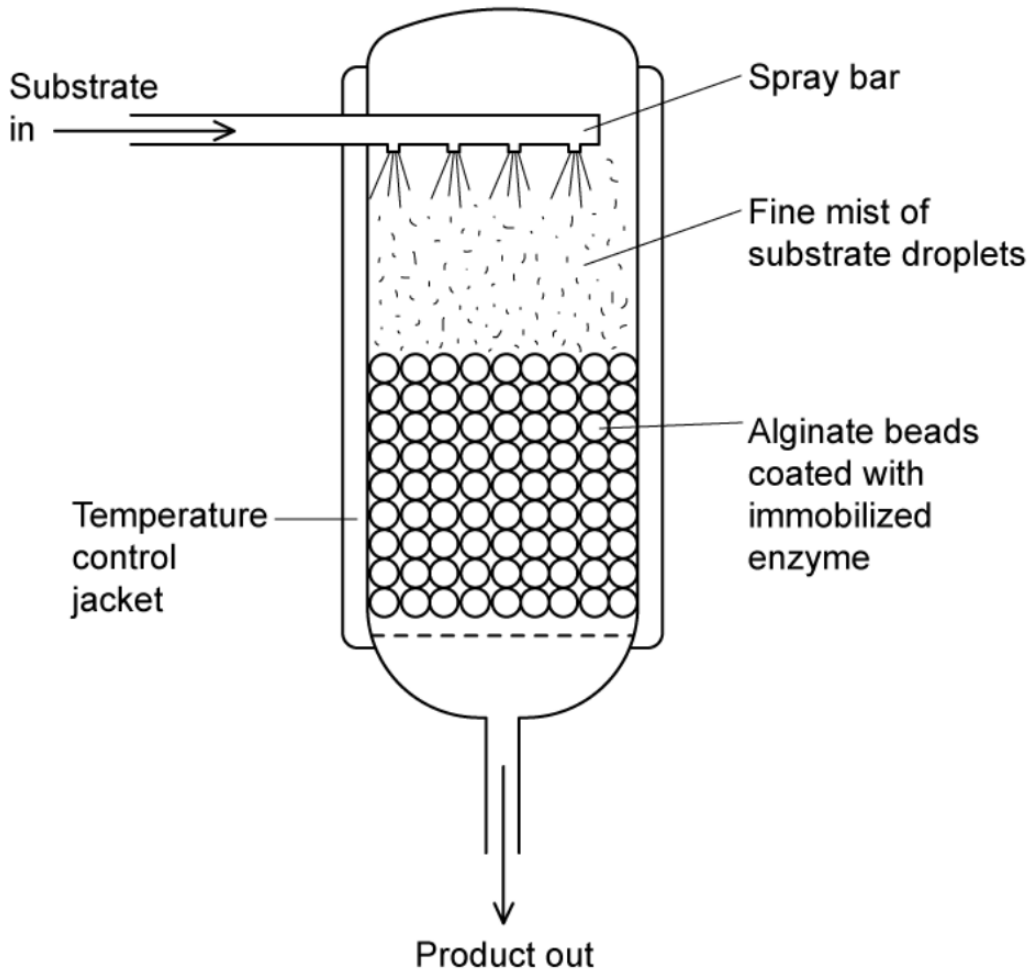

b) The diagram below shows a typical packed-bed immobilised enzyme reactor for a continuous production process in the food industry.

State **three** benefits of using immobilised enzymes, as opposed to enzymes that are allowed to mix freely with the substrate.

[3 marks]

© 2015–2023 Save My Exams, Ltd. · Revision Notes, Topic Questions, Past Papers

Question 4c

c) The process of binding an enzyme to an immobile matrix for the purposes of enzyme immobilisation has, in some cases, led to a reduction in the enzyme's activity level.

Suggest, with a reason, how the process of immobilisation could cause the change in enzyme activity after immobilisation.

[2 marks]

© 2015–2023 Save My Exams, Ltd. · Revision Notes, Topic Questions, Past Papers

Question 5a

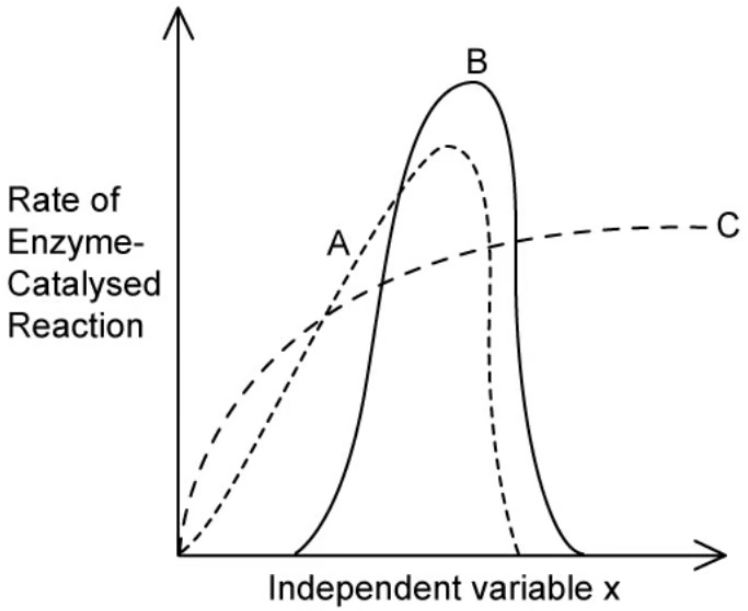

One mark is available for clarity of communication throughout this question.

a) The sketch graph below shows the effects of varying the level of the independent variable, X, on the rate of an enzyme-controlled reaction. Lines **A**, **B**, and **C** represent three different independent variables which could be X.

(i) Identify the independent variables that would cause lines **A**, **B**, and **C**.

(ii) Use your knowledge of enzyme activity to explain the changes in reaction rate shown by lines **A**, **B** and **C**.

[7 marks]

© 2015–2023 Save My Exams, Ltd. · Revision Notes, Topic Questions, Past Papers

Question 5b

b) Outline the method used in the production of lactose-free milk from dairy milk.

[4 marks]

Question 5c

c) An experiment was set up to investigate the effect of temperature on an enzyme-catalysed reaction in which the reaction mixture changes from clear-colourless to clear-dark blue as the reaction progresses.

Describe:

(i) How the independent variable in the experiment could be controlled.

(ii) How a colorimeter could be used to measure colour change.

[4 marks]

© 2015–2023 Save My Exams, Ltd. · Revision Notes, Topic Questions, Past Papers

© 2015–2023 Save My Exams, Ltd. · Revision Notes, Topic Questions, Past Papers