4.1 Species, Communities, Ecosystems & Energy Flow

Question Paper

Course	DP IB Biology
Section	4. Ecology
Topic	4.1 Species, Communities, Ecosystems & Energy Flow
Difficulty	Easy

Time allowed: 10

Score: /5

Percentage: /100

© 2015–2023 Save My Exams, Ltd. · Revision Notes, Topic Questions, Past Papers

Question 1

Which is the correct definition for a species?

A. A group of organisms which look similar.

B. A group of organisms with similar characteristics.

C. A group of organisms which can interbreed to produce fertile offspring.

D. A group of living things.

[1 mark]

Question 2

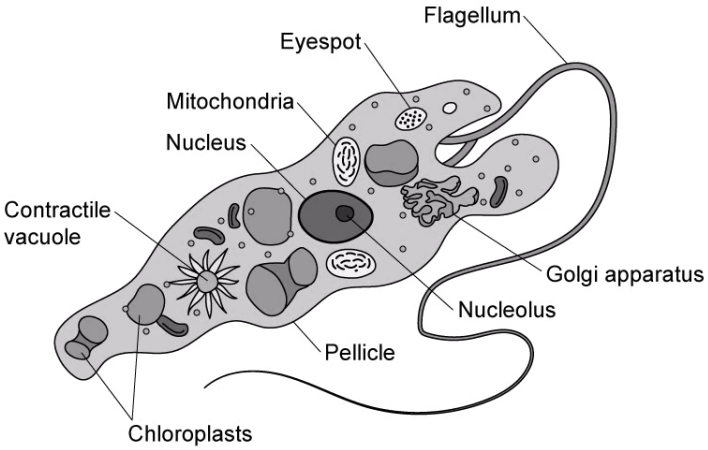

Euglena is an autotroph.

Identify, from the diagram, the feature which indicates this is an autotrophic organism.

A. Nucleolus

B. Chloroplast

C. Contractile vacuole

D. Mitochondria

[1 mark]

© 2015–2023 Save My Exams, Ltd. · Revision Notes, Topic Questions, Past Papers

Question 3

Which option correctly lists some abiotic features of an ecosystem?

A. Mineral ions, light intensity, temperature

B. Competition, predation

C. pH, producers, mineral ions

D. Wind speed, decomposition, mineral ions

[1 mark]

Question 4

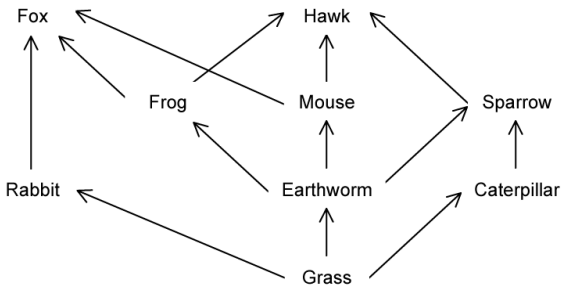

Identify the main energy transfers carried out by the organisms in the food web below:

	Grass	Rabbit
A	light → chemical	chemical → light
B	chemical → light	kinetic → heat
C	light → heat	chemical → thermal
D	light → chemical	chemical → kinetic

[1 mark]

© 2015–2023 Save My Exams, Ltd. · Revision Notes, Topic Questions, Past Papers

Question 5

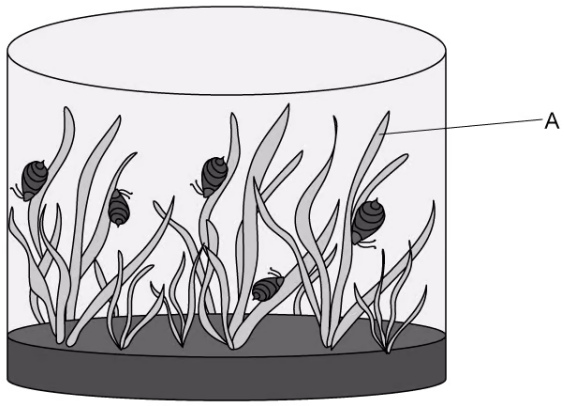

A simple aquatic mesocosm is shown below

Why is **A** an important component of the mesocosm?

A. **A** provides protection for the primary consumers from predators.

B. **A** converts heat energy to chemical energy.

C. **A** provides carbohydrates and oxygen to support the mesocosm.

D. **A** helps to maintain a stable temperature.

[1 mark]

© 2015–2023 Save My Exams, Ltd. · Revision Notes, Topic Questions, Past Papers