11.1 Antibody Production & Vaccination

Question Paper

Course	DP IB Biology
Section	11. Animal Physiology (HL Only)
Topic	11.1 Antibody Production & Vaccination
Difficulty	Easy

Time allowed: 60

Score: /49

Percentage: /100

© 2015–2023 Save My Exams, Ltd. · Revision Notes, Topic Questions, Past Papers

Question 1a

a)
Antigens are molecules which trigger and immune response in the human body.

Complete the table by adding a **(✓)** to show which of the features is true for antigens.

Feature	A feature of antigens (✓)
Allow cell-to-cell recognition	
Can be glycolipids or glycoproteins	
Found on the surface of all pathogens only	
Responsible for allergic reactions	
Produced by activated B-lymphocytes	
Trigger complement proteins	

[3 marks]

[3 marks]

Question 1b

b)
Blood donors who have blood type O- are considered 'universal donors' meaning they can donate blood to recipients of all other blood types without causing agglutination of the blood.

Which blood type is a universal receiver of blood?

[1 mark]

[3 marks]

© 2015–2023 Save My Exams, Ltd. · Revision Notes, Topic Questions, Past Papers

Question 1c

c)
State what component of a blood cell determines blood group of an individual.

[1 mark]

[1 mark]

© 2015–2023 Save My Exams, Ltd. · Revision Notes, Topic Questions, Past Papers

Question 2a

a)
The image shows part of the the specific immune response.

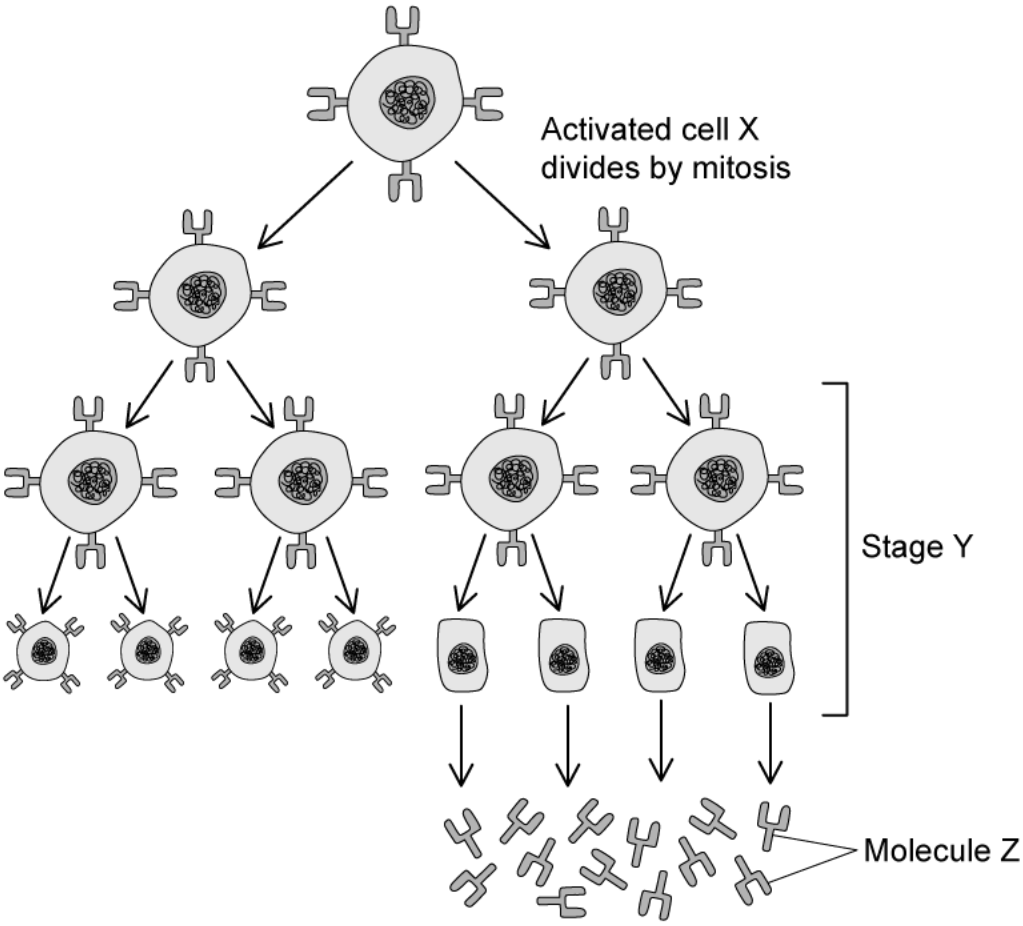

© 2015–2023 Save My Exams, Ltd. · Revision Notes, Topic Questions, Past Papers

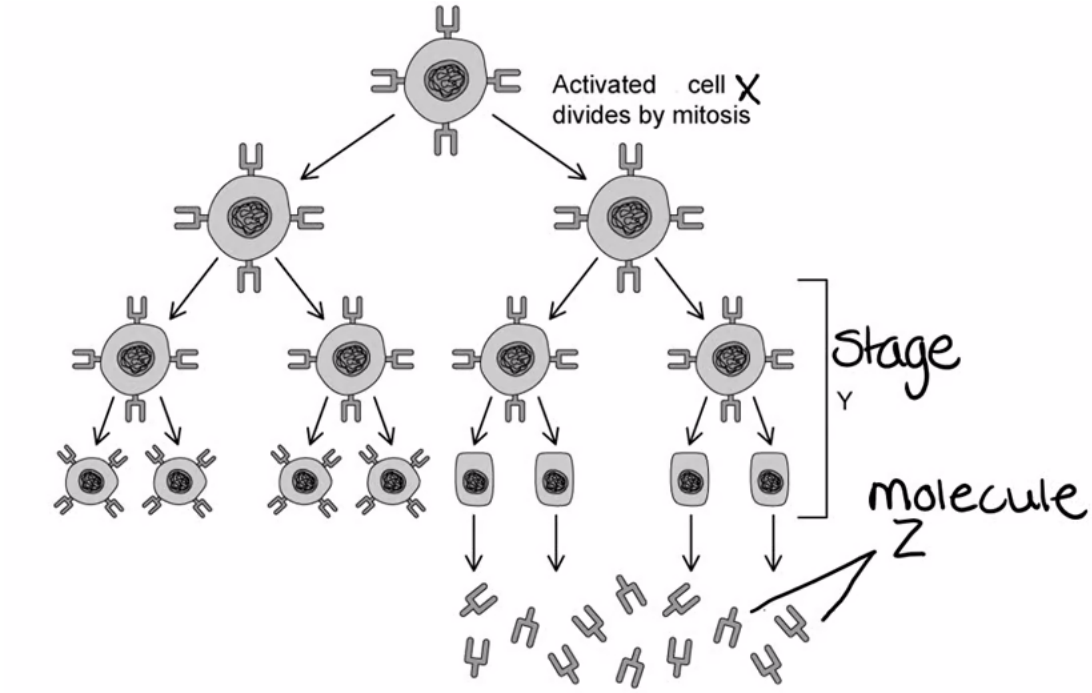

i)
Identify the cell type represented by cell **'X'**

[1 mark]

ii)
Identify the molecules labelled **'Z'**

[1 mark]

[1 mark]

Question 2b

b)
Name the stage **Y** from the image in part **a)** and describe what occurs during this stage of the immune response.

[2 marks]

[1 mark]

Question 2c

c)
Give two ways in which a primary immune response is different to a secondary immune response.

[2 marks]

[2 marks]

© 2015–2023 Save My Exams, Ltd. · Revision Notes, Topic Questions, Past Papers

Question 2d

d)
A secondary immune response relies on the presence of two key components within the blood of an individual.

Name these components.

[2 marks]

[2 marks]

Question 2e

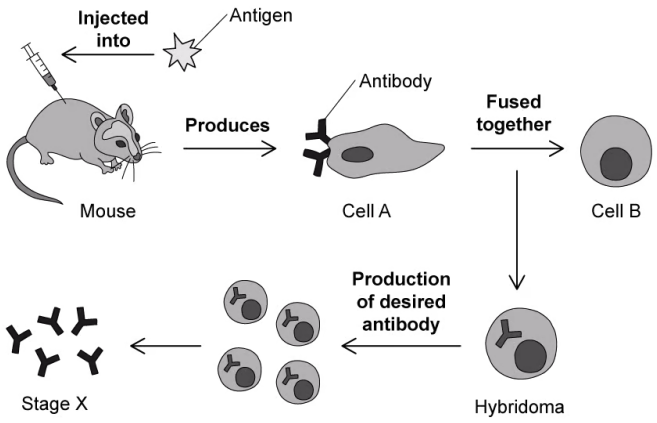

e)
Monoclonal antibodies are artificially produced antibodies which have multiple applications in science and medicine. The process of producing monoclonal antibodies can be seen below.

i)
Which cell from cell **A** and cell **B**, represents the tumour cell used to give the hybridoma cell immortality.

[1 mark]

ii)
Give one use of the monoclonal antibodies isolated in stage **X**.

[1 mark]

[2 marks]

© 2015–2023 Save My Exams, Ltd. · Revision Notes, Topic Questions, Past Papers

Question 3a

a)
Antibodies are produced to destroy pathogens that have invaded the body.

Some of the mechanisms for destruction of pathogens are detailed below.

Complement activation	Antibodies trigger proteins which create holes in the cell walls of pathogens
	Antibodies attach to bacteria making them identifiable to phagocytes
Agglutination	Antibodies cause clumping together of pathogens
Opsonisation	Antibodies can act as antitoxins by binding to toxins
	Antibodies can attach to flagella of bacteria making them less active

Match up the labels to the correct descriptions.

[3 marks]

[3 marks]

© 2015–2023 Save My Exams, Ltd. · Revision Notes, Topic Questions, Past Papers

Question 3b

b)
Vaccinations are given to individuals in order to trigger a specific immune response.

Some vaccines contain attenuated versions of pathogens.

i)
State why attenuation is important.

[1 mark]

ii)
What is meant by a specific immune response?

[1 mark]

[2 marks]

Question 3c

c)
Some new diseases originate from animal populations and so current vaccines would not be effective in preventing infection.

i)
What is the term given to diseases which are able to cross the species barrier

[1 mark]

ii)
Give **two** examples of diseases which have crossed the species barrier.

[2 marks]

[3 marks]

© 2015–2023 Save My Exams, Ltd. · Revision Notes, Topic Questions, Past Papers

Question 3d

d)
Explain why current vaccines could not provide immunity from new diseases which may have crossed the species barrier or mutated from previously encountered diseases.

[3 marks]

[3 marks]

Question 4a

a)
Smallpox was a deadly disease caused by a pathogen which was finally eradicated in 1980.

i)
Define the term pathogen.

[1 mark]

ii)
Identify the type of pathogen which caused the development of smallpox.

[1 mark]

[2 marks]

Question 4b

b)
Prior to the development of Jenner's smallpox vaccination, doctors in the 1700's used a method which involved scratching smallpox material, into the arms of patients to trigger mild symptoms.

State the name of this method used by doctors.

[1 mark]

[1 mark]

© 2015–2023 Save My Exams, Ltd. · Revision Notes, Topic Questions, Past Papers

Question 4c

c)
Under current legislation, the methods by which Edward Jenner developed the vaccination for smallpox would not be approved by the Research Ethics Committee.

Indicate with a (✓) which of the following statements correctly identifies a reason why Jenner's methods would not have been accepted.

Statement	(✓)
Jenner observed the response of milkmaids to infection of cowpox	
Jenner carried out tests on animals before investigating the effects on humans	
Jenner infected a child with smallpox prior to using his vaccination	
Jenner did not carry out laboratory research	
Jenner hypothesised that milkmaids would not be affected by smallpox	
Jenner created a cowpox vaccination which successfully gave a 9-year old boy immunity to smallpox	

[Total: 3 marks]

[3 marks]

Question 4d

d)
Smallpox was eventually eradicated in 1980 as a result of a global eradication program implemented by the World Health Organisation.

The success of the program was attributed to many factors.

Describe two features of the program which resulted in its eventual success.

[2 marks]

[2 marks]

© 2015-2023 Save My Exams, Ltd. · Revision Notes, Topic Questions, Past Papers

Question 5a

a)
Describe the changes in blood antibody concentration after initial and secondary infection from one pathogen.

[4 marks]

[4 marks]

Question 5b

b)
Allergens such as pollen trigger the release of histamines into the blood, which lead to the development of symptoms which are characteristic of an allergic reaction.

List the symptoms which may result from histamine release in the blood.

[4 marks]

[4 marks]

© 2015–2023 Save My Exams, Ltd. · Revision Notes, Topic Questions, Past Papers

Question 5c

c)
Describe how the study of epidemiology allows a greater understanding of diseases globally.

[7 marks]

[7 marks]

© 2015–2023 Save My Exams, Ltd. · Revision Notes, Topic Questions, Past Papers